Monday

Green Group

1. For each group, write the ratio of one group compared to the other.

a.

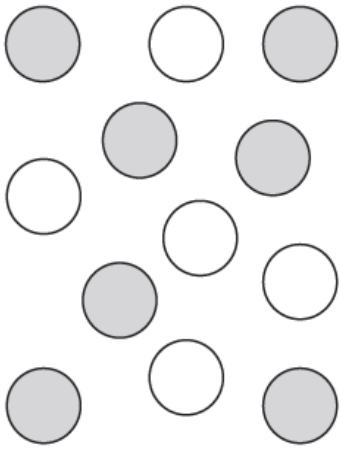

What is the ratio of grey to white?

:

b.

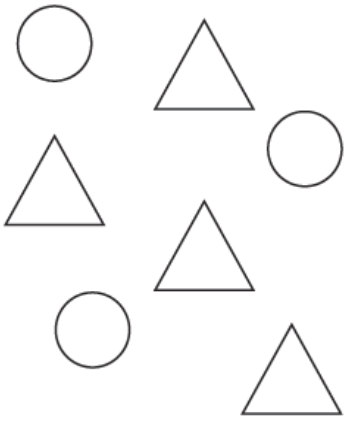

What is the ratio of triangles to circles?

:

c.

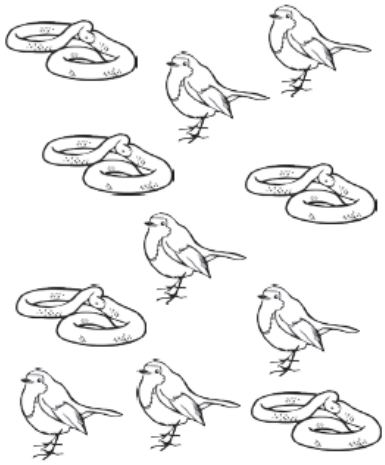

What is the ratio of snakes to birds?

:

d.

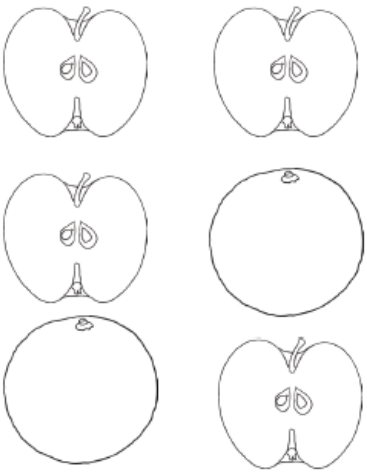

What is the ratio of oranges to apples?

:

e.

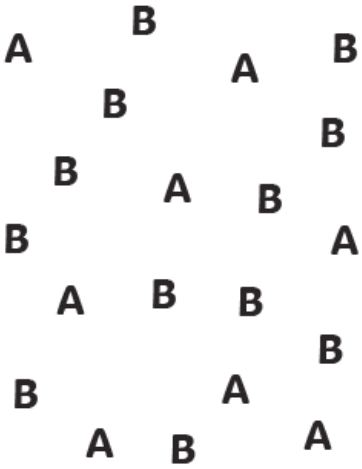

What is the ratio of A to B?

:

f.

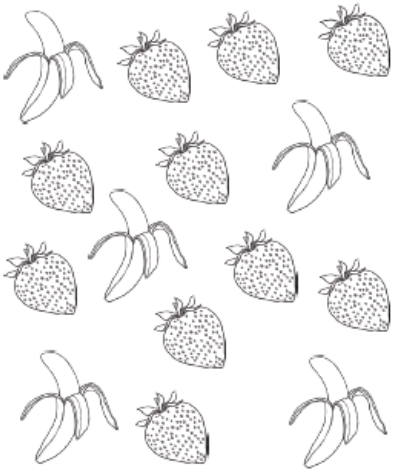

What is the ratio of strawberries to bananas?

: